Q.1.

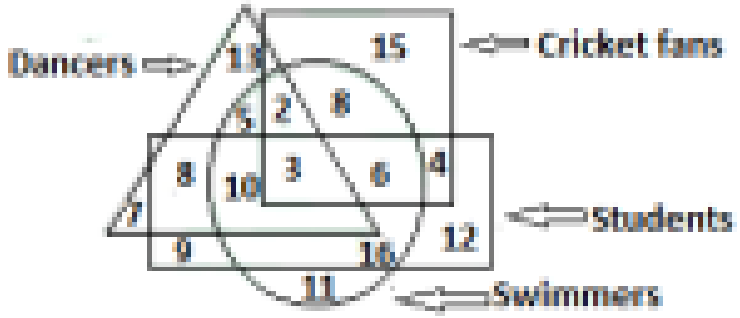

In the following diagram the triangle represents 'dancers', the circle represents 'swimmers', the rectangle represents 'students' and the square represents 'cricket fans'. The numbers in different segments show the number of persons.

SSC CPO 12/03/2019 (Morning)

How many student dancers are swimmers but not cricket fans?

(a) 15 (b) 10 (c) 3 (d) 13

Q.2.

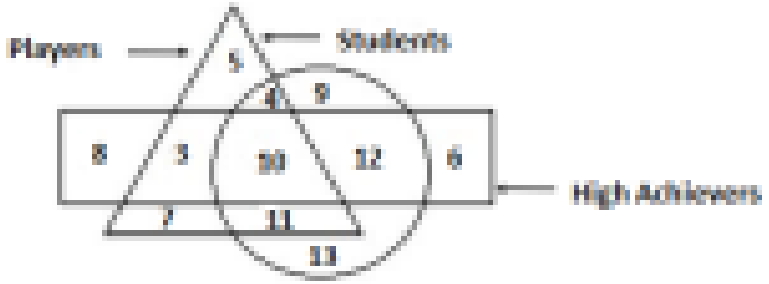

In the following diagram, the triangle represents the players, the circle represents the 'students', the rectangle represents the 'high achievers'. The numbers given in the different sections indicate the number of people.
SSC CPO 12/03/2019 (Morning)

How many great achievers are not sportsmen?

(a) 15 (b) 13 (c) 12 (d) 3

Q. Cats, Pets, Dogs

(a) 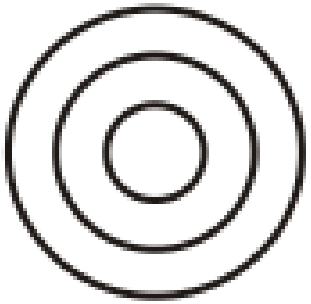

(b) 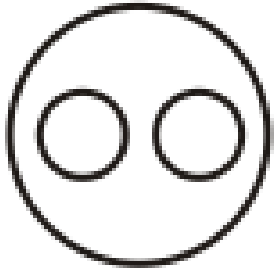

(c) 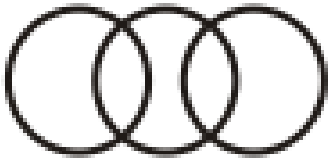

(d) 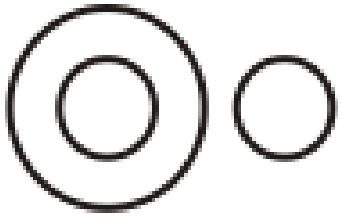

Which of the following diagrams indicates the best relation between Travelers, Train and Bus ?

(A) 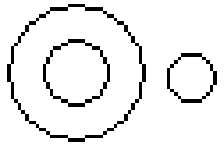

(B) 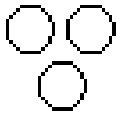

(C) 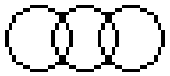

(D) 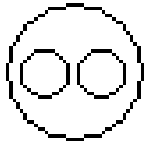

Q.5.

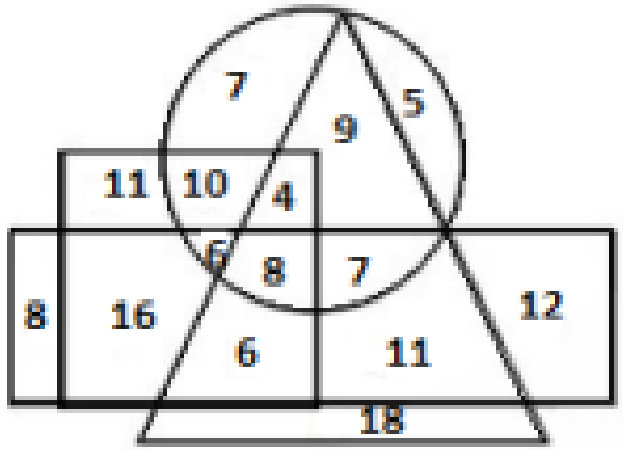

In the following diagram, the triangle represents 'actors', the circle represents 'male', the rectangle represents 'painters' and the square represents 'artists'. The numbers in different segments show the number of persons.

SSC CPO 12/03/2019 (Evening)

How many male actors are painters but not artists?

(a) 13 (b) 7 (c) 8 (d) 15

Which diagram correctly represents the relationship between Human beings, Teachers, Graduates?

(a)

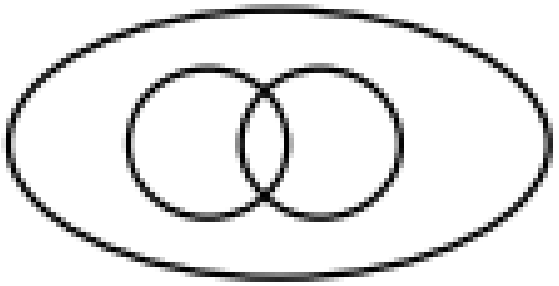

(b)

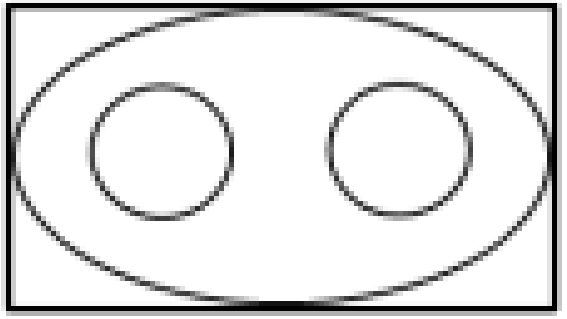

(c)

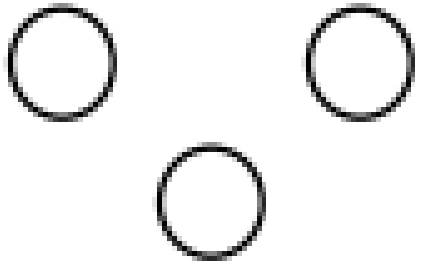

(d)

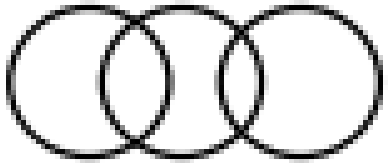

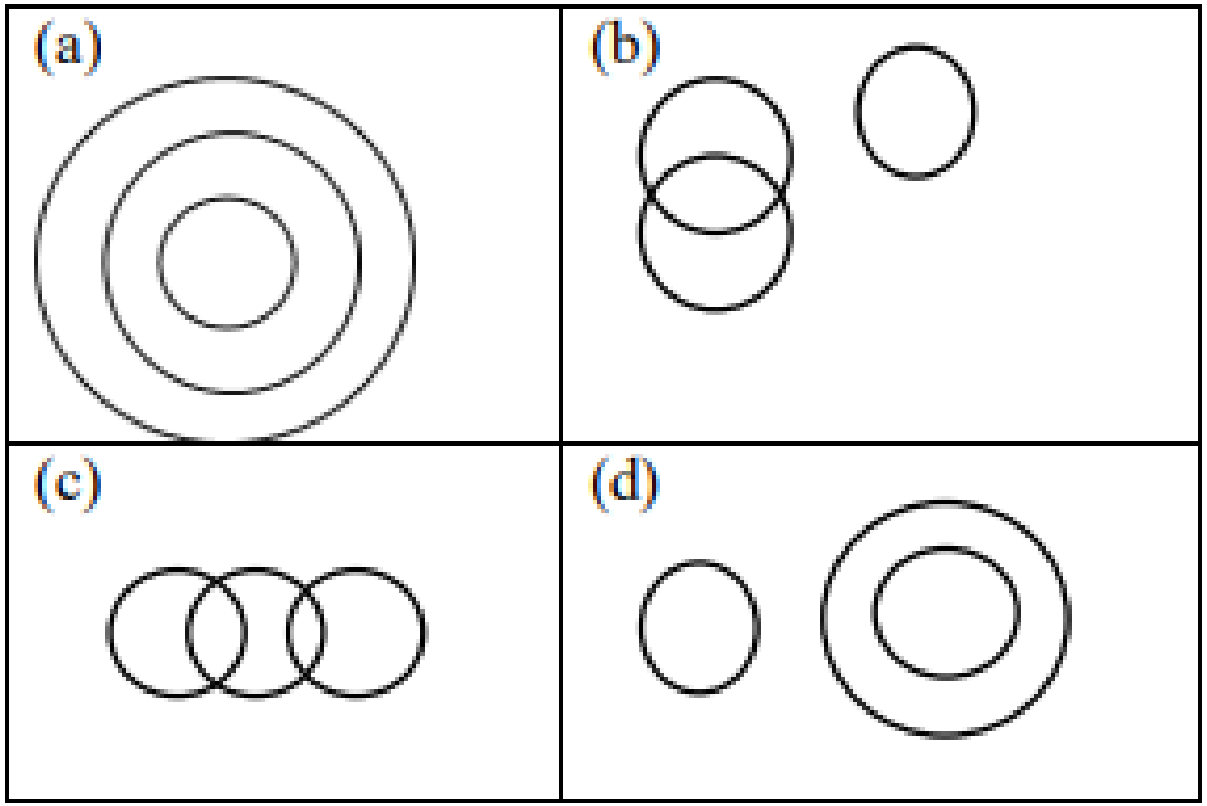

Which of the following four diagram represent correctly the relationship between musician, instrumentalists, violinists?

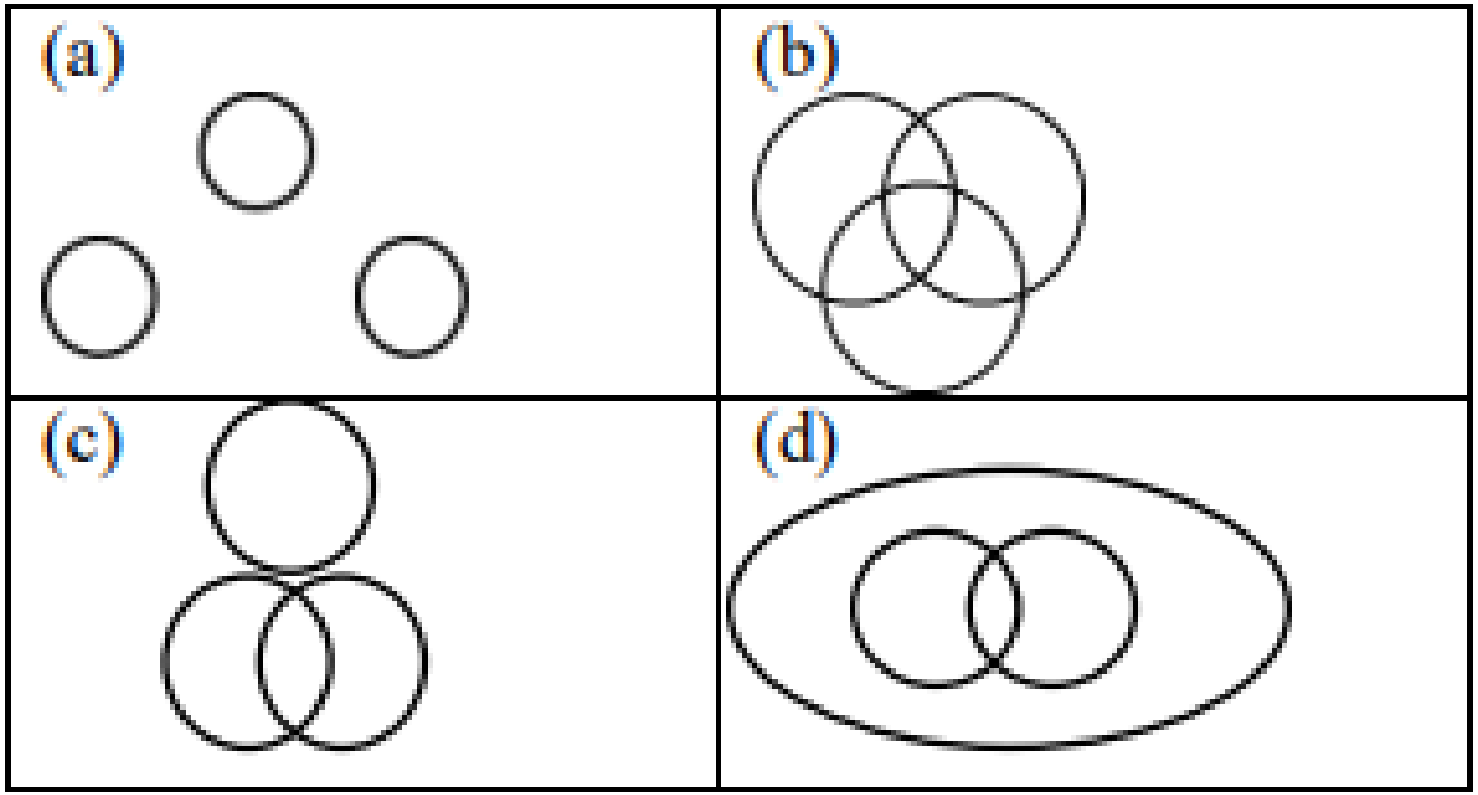

Selects the figures which represent the relationship between athletes, football players and cricket-players.

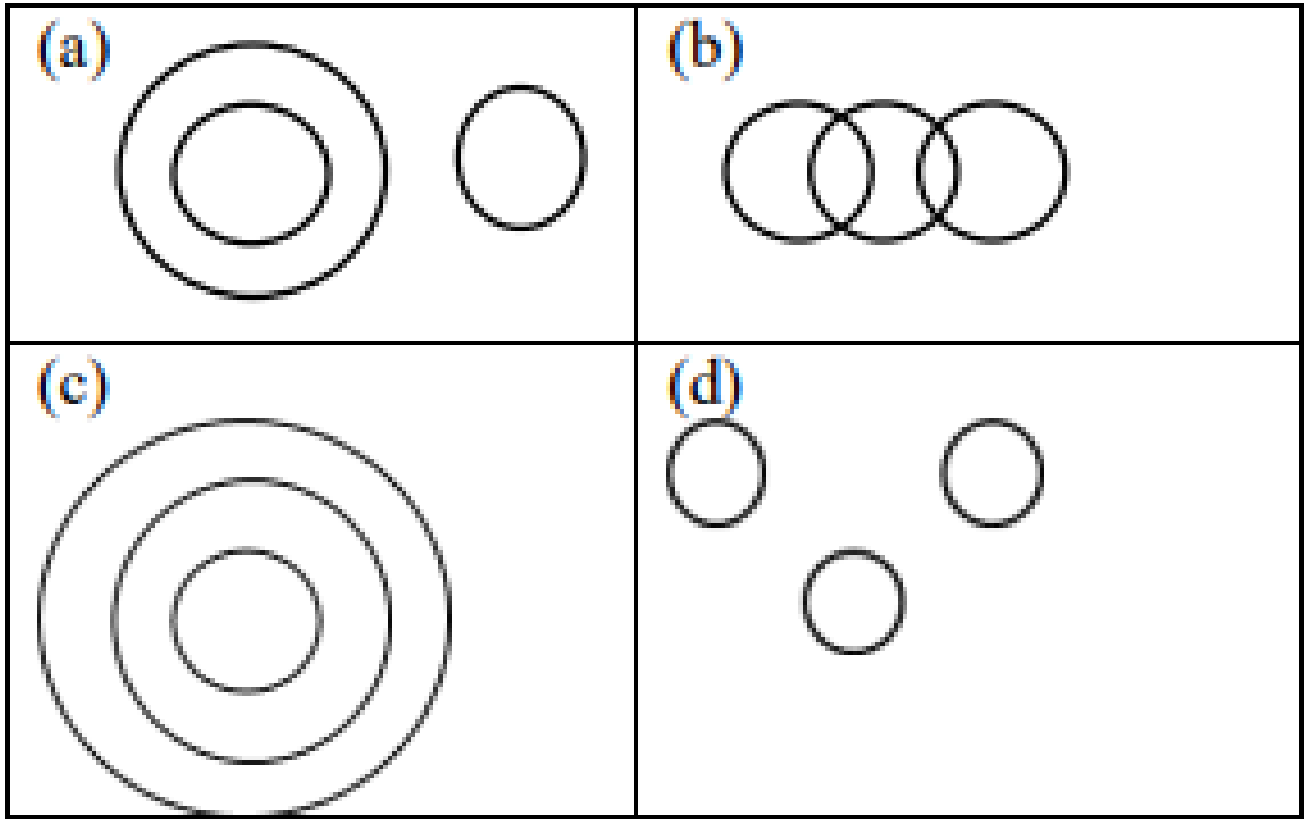

Which of the following diagram represents the country, states and District?

Which one of the following diagrams best depicts the relationship among Human Society-Youth Club. Political Party and Youths?

(a)

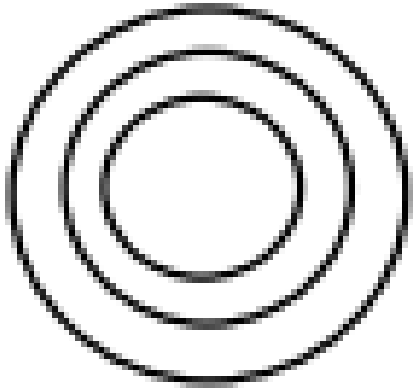

(b)

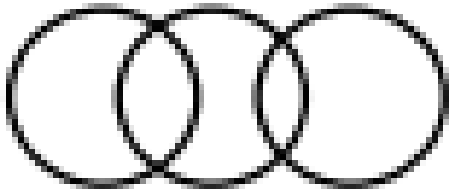

(c)

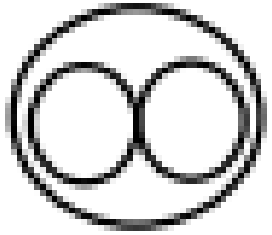

(d)

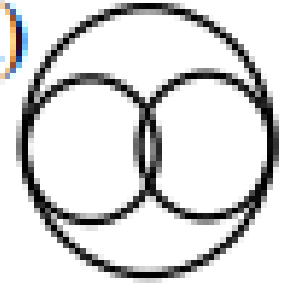

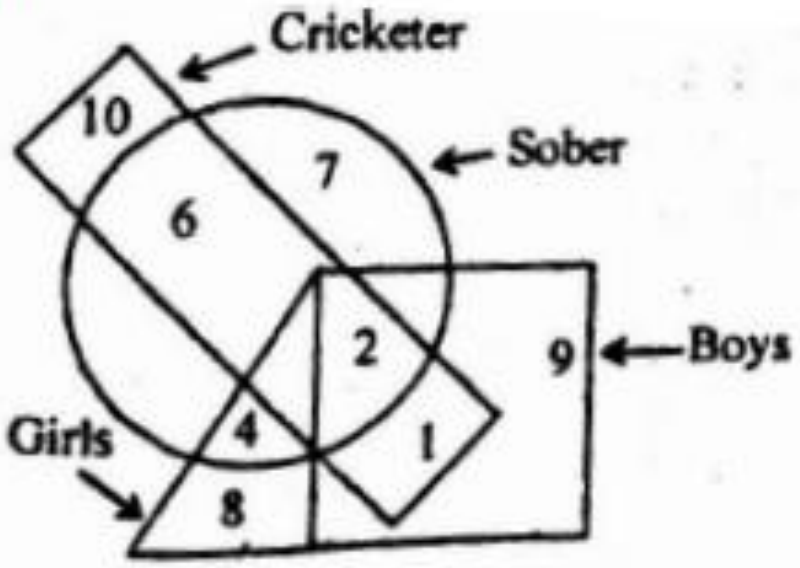

In the following figure, the boys who are cricketer and sober are indicated by which number?

(a) 6 (b) 5
(c) 4 (d) 2

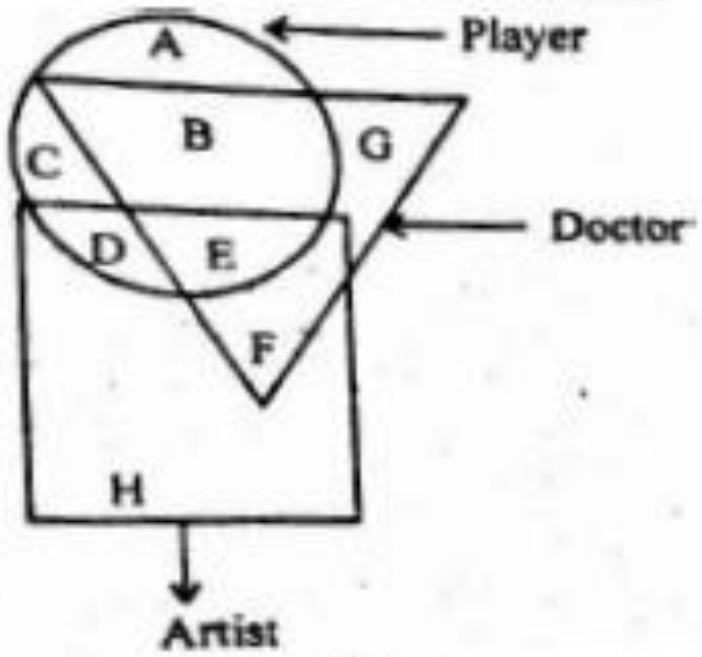

In the following venn diagram identify the better which denotes players who are also doctors but not artist.

(a) B + E
(b) E
(c) B
(d) A

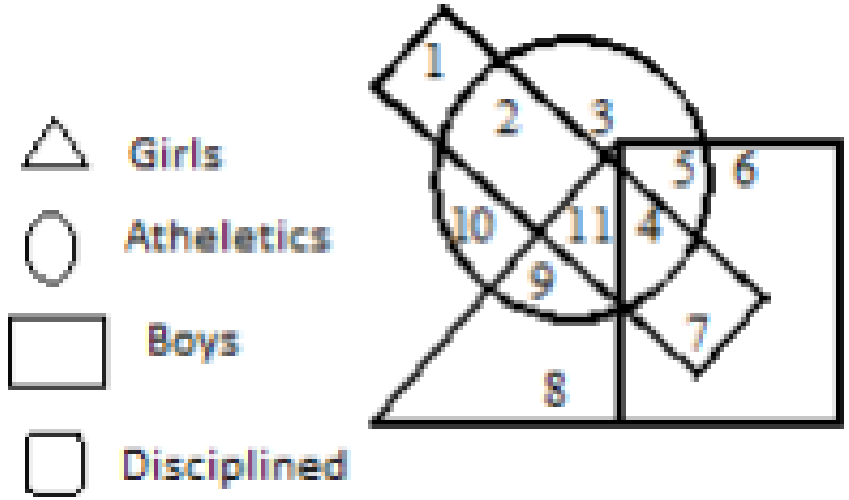

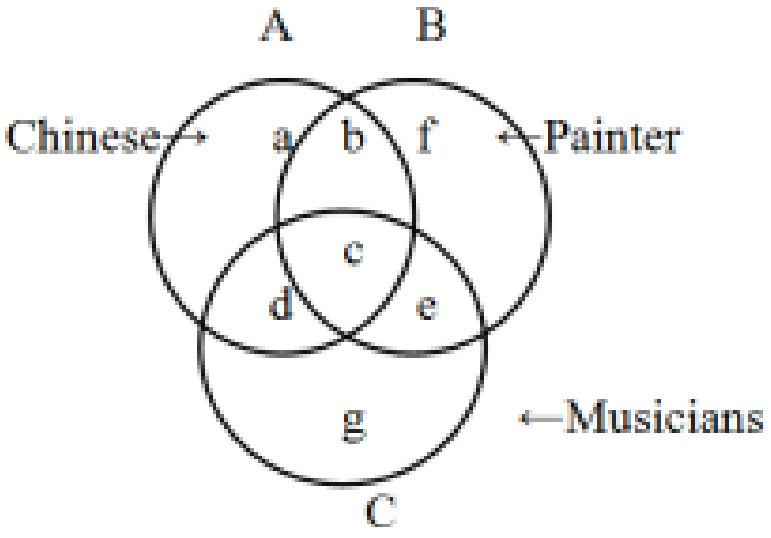

The boys who are athletic and are disciplined are indicated by which numbers.

(a) 1 (b) 4

(c) 6 (d) 10

Chinese who are painters but not musicians?

(a) b (b) c

(c) d (d) g

Painter who are neither Chinese nor musician?

(a) b (b) c

(c) F (d) g

Chinese who are musicians but not painters?

(a) d (b) c

(c) b (d) a

Chinese who are painters as well as musicians?

(a) a (b) b

(c) c (d) d

Identify the diagram that best represents the relationship among classes given below:

Food, Curd, Spoons

(a)

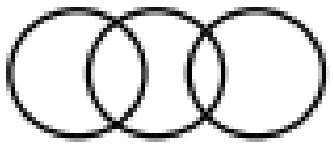

(b)

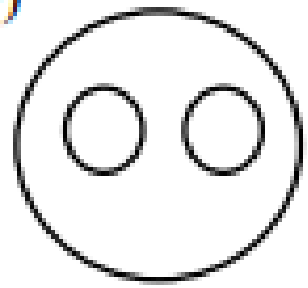

(c)

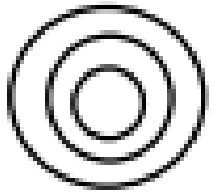

(d)

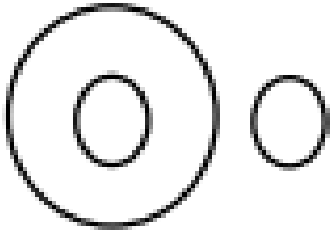

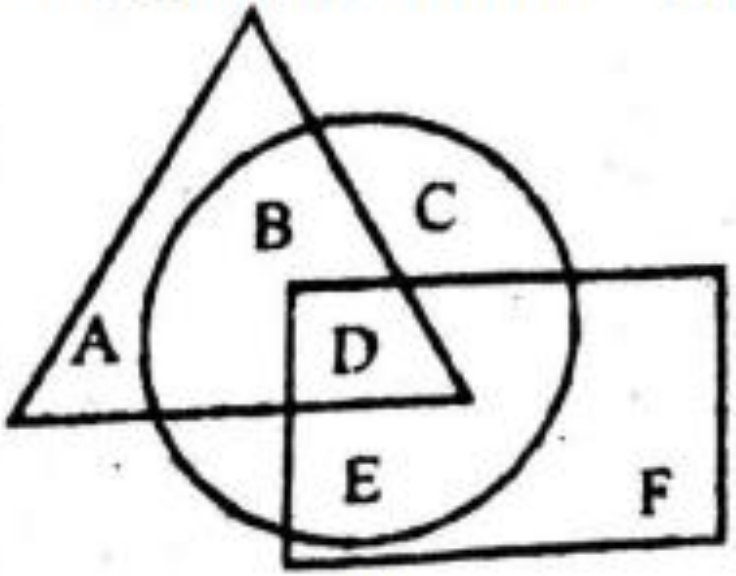

In the given figure, the circle represents boys, trianglere presents players and square represents rurals. What portion represents rural sports boys.

(a) E
(b) F
(c) D
(d) B

Directions (Qs. 21-30): In each of these questions, three words are related in some way. The relationship among the words is question can best represents by one of the five diagram.

21.

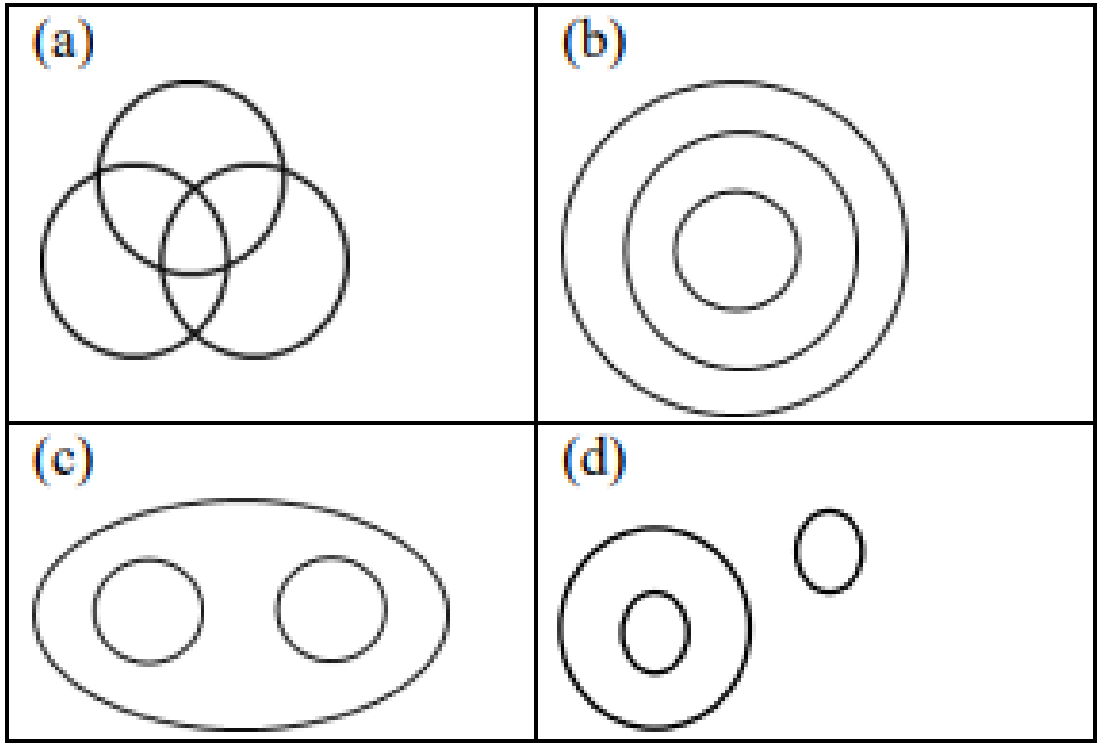

Cabinet, Home Minister, Minister.

22.

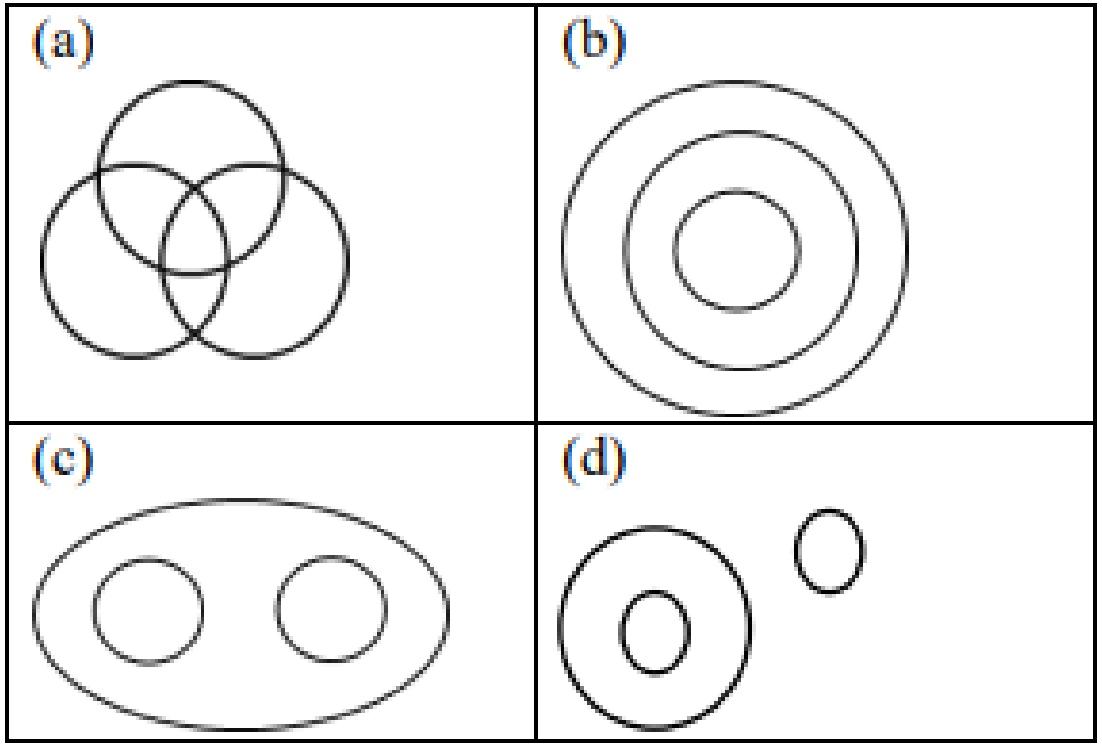

Professors, Researchers, Scientists.

23.

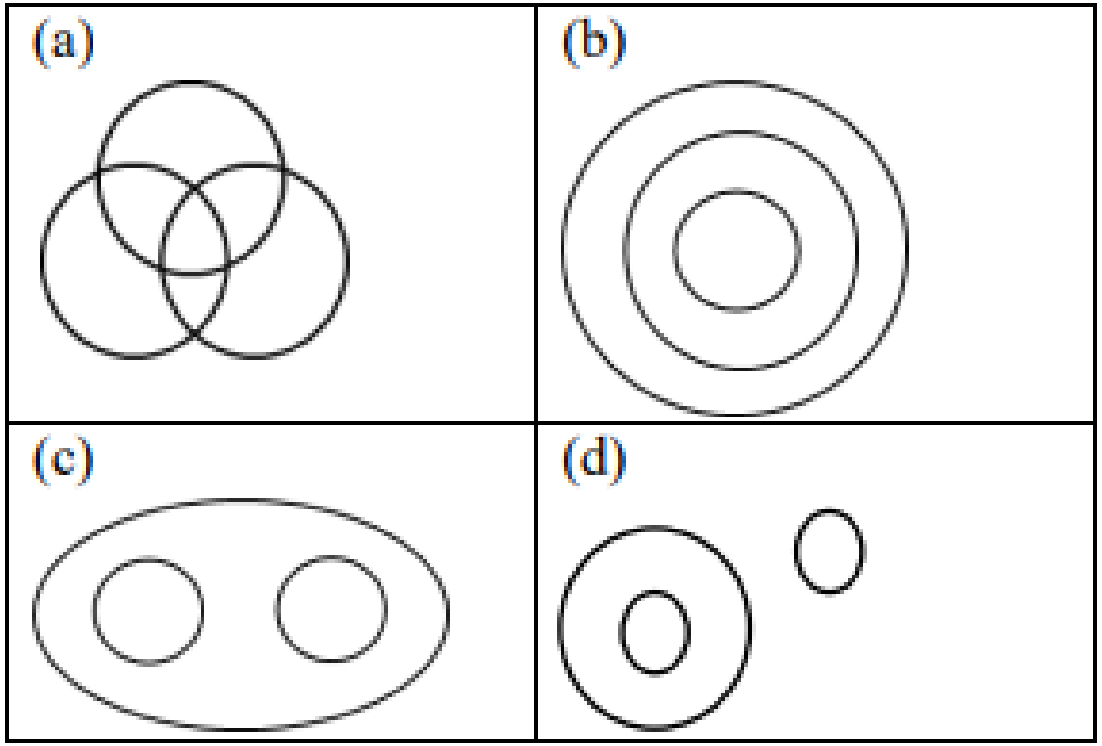

Men, Rodents, Living beings.

24.

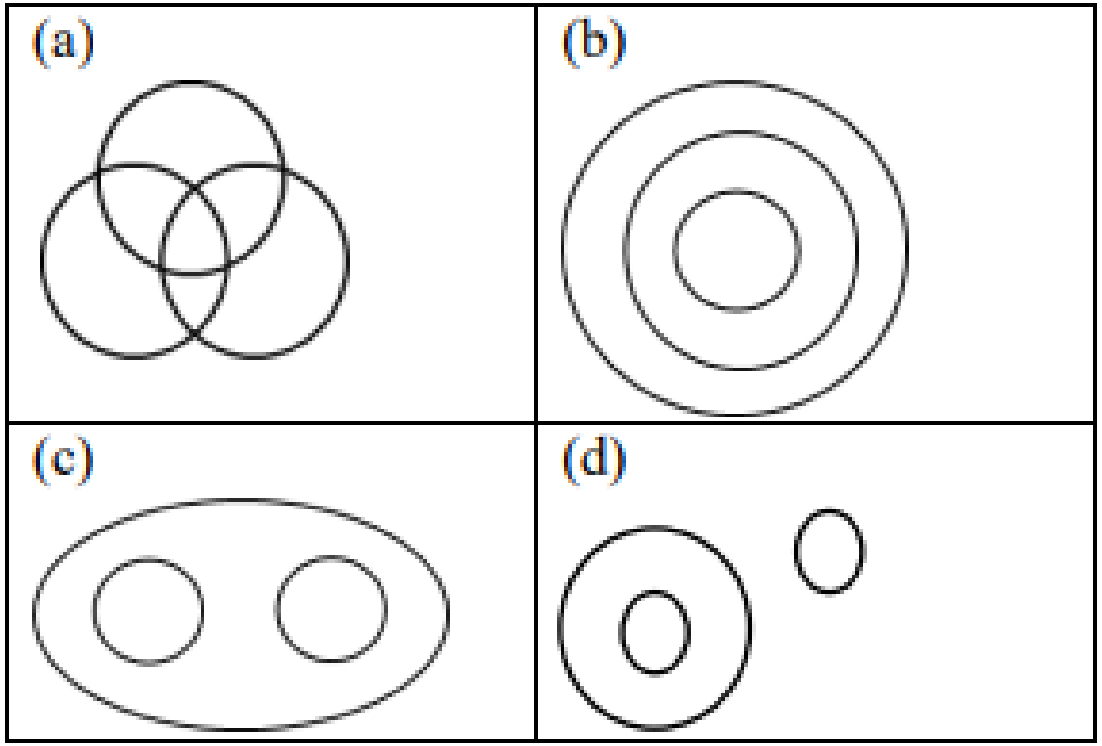

Parents, Mothers, Fathers

25.

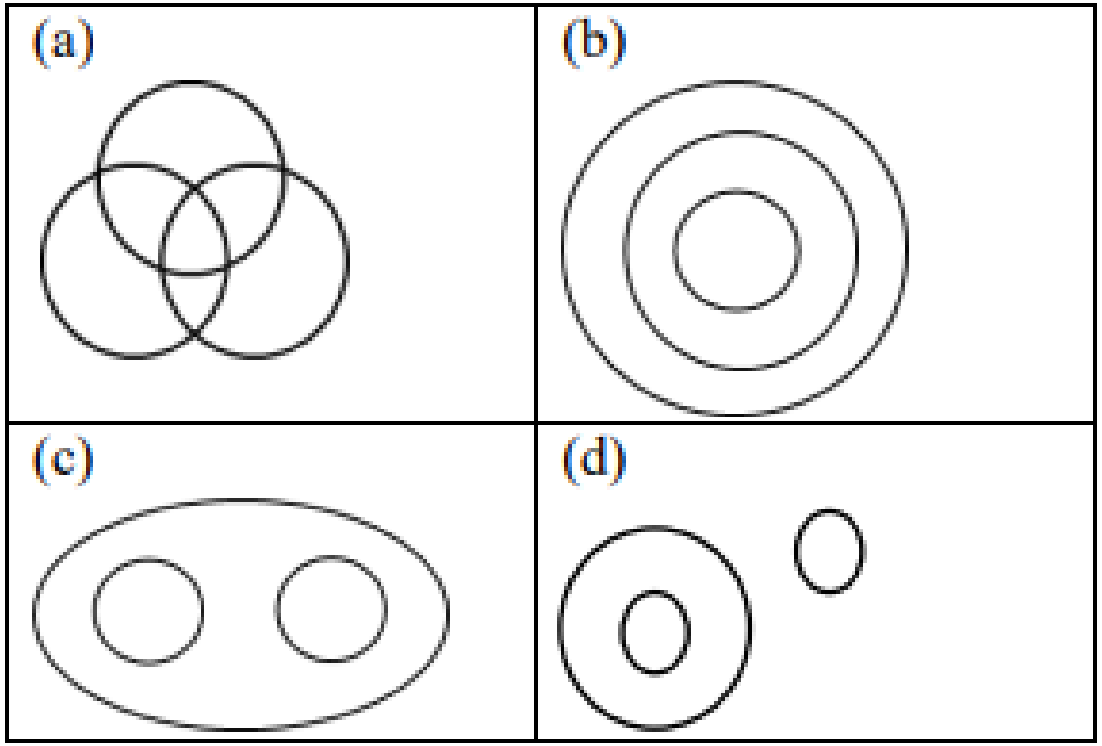

Nitrogen, Ice, Air.

26.

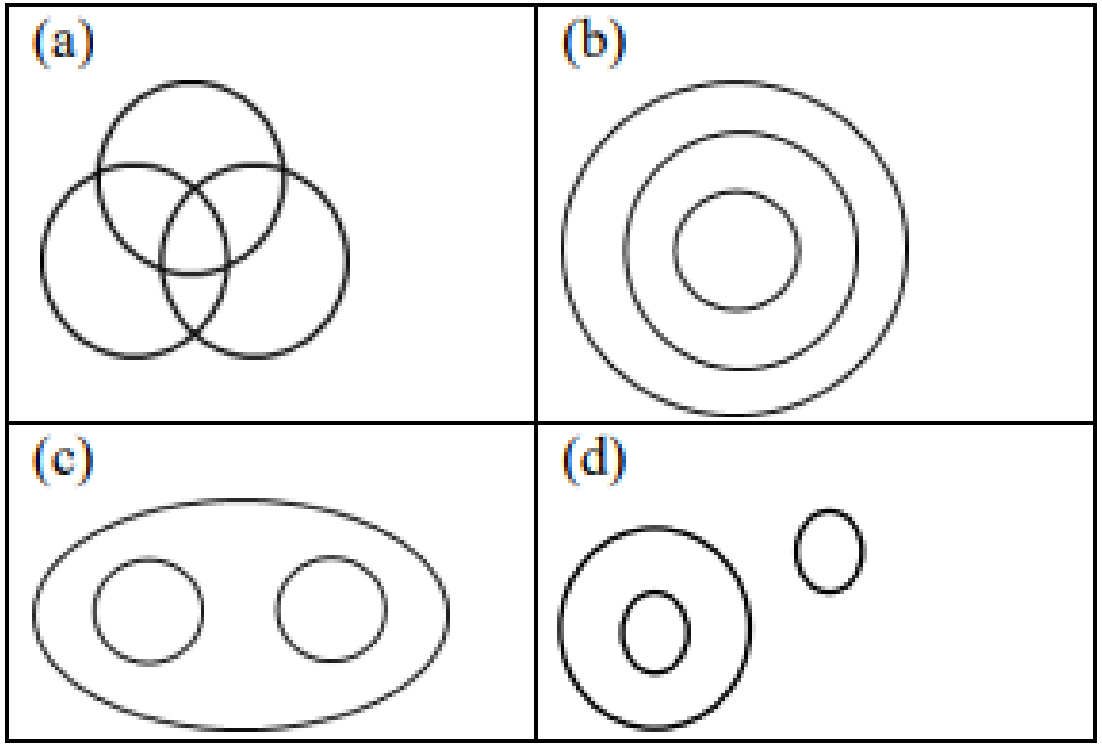

Musicians, Singers, Women

27.

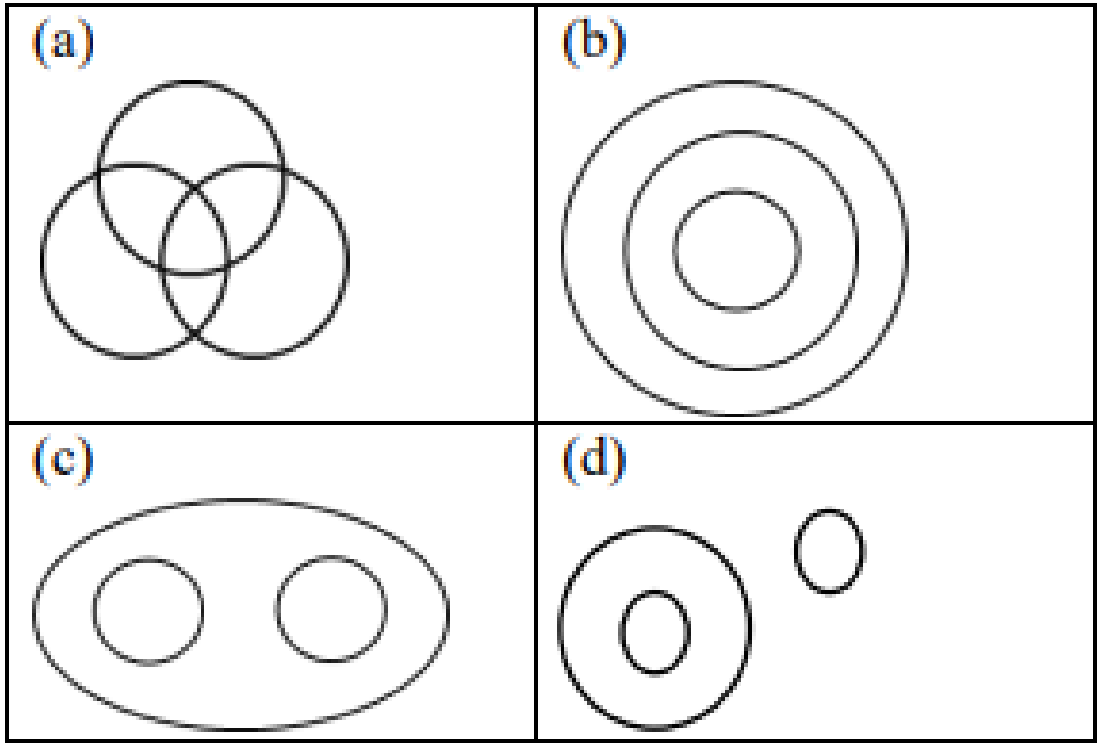

Elephants, Carnivore, Tiger.

28.

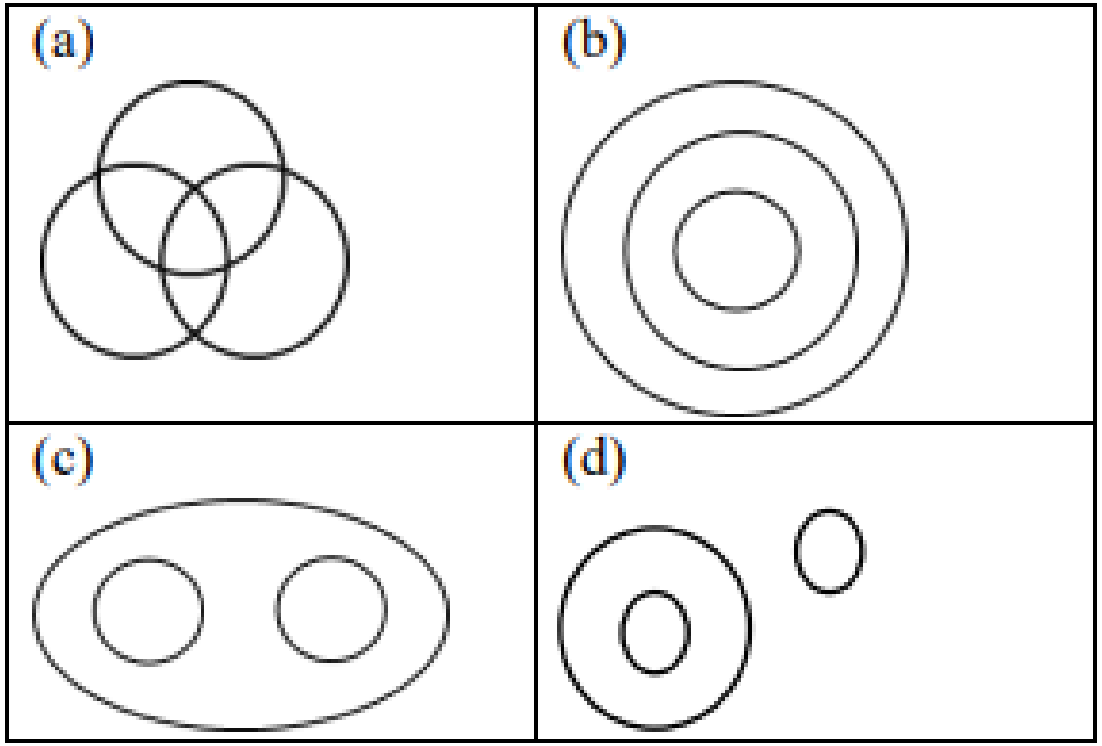

Rings, Ornaments, Diamond Rings.

29.

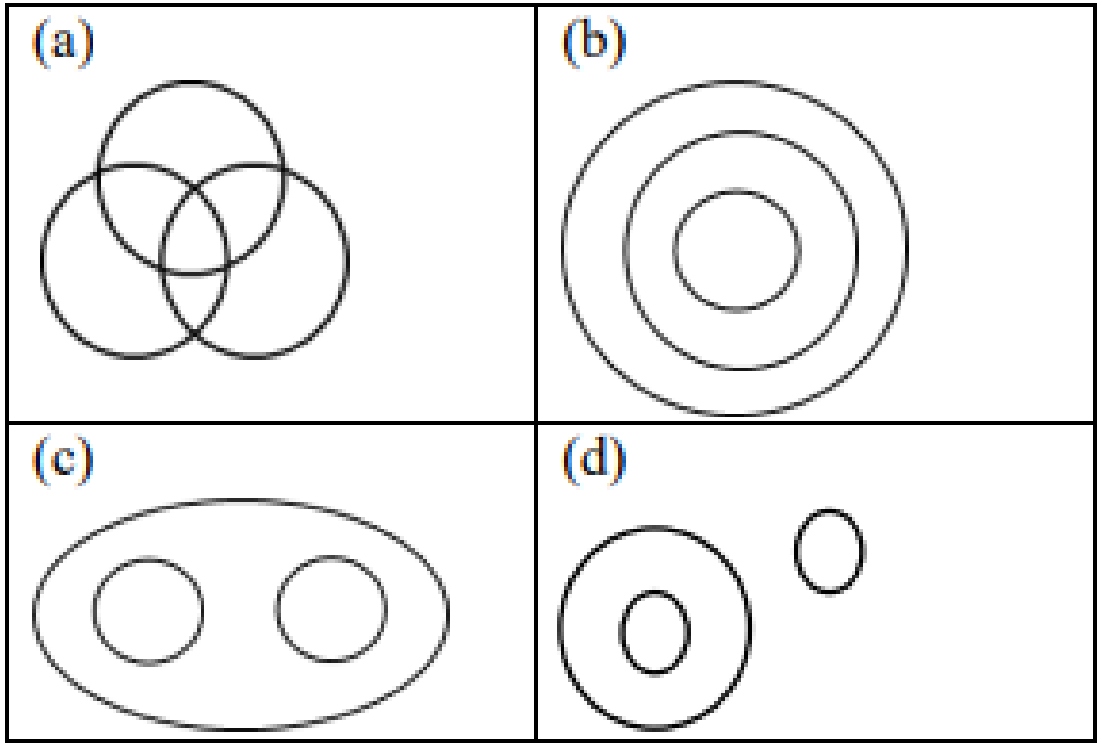

Indoor games, Chess, Table tennis.

30.

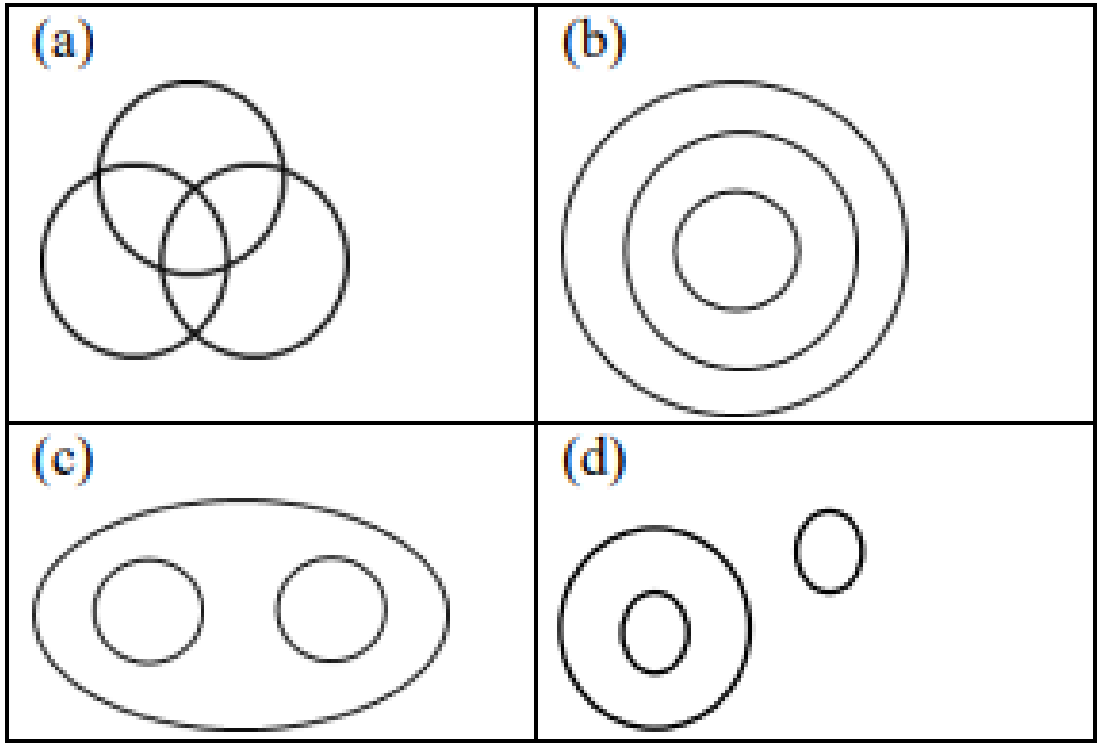

Fish, Herring, Animal living in water